OCR
RECOGNISING ACHIEVEMENT

ADVANCED SUBSIDIARY GCE

MATHEMATICS

4721

Core Mathematics 1

QUESTION PAPER

Candidates answer on the Printed Answer Book

OCR Supplied Materials:
- Printed Answer Book 4721
- List of Formulae (MF1)

Other Materials Required:
None

Monday 24 May 2010
Afternoon

Duration: 1 hour 30 minutes

INSTRUCTIONS TO CANDIDATES
These instructions are the same on the Printed Answer Book and the Question Paper.

- Write your name clearly in capital letters, your Centre Number and Candidate Number in the spaces provided on the Printed Answer Book.
- **The questions are on the inserted Question Paper.**
- **Write your answer to each question in the space provided in the Printed Answer Book.** Additional paper may be used if necessary but you must clearly show your Candidate Number, Centre Number and question number(s).
- Use black ink. Pencil may be used for graphs and diagrams only.
- Read each question carefully and make sure that you know what you have to do before starting your answer.
- Answer **all** the questions.
- Do **not** write in the bar codes.
- You are **not** permitted to use a calculator in this paper.
- Give non-exact numerical answers correct to 3 significant figures unless a different degree of accuracy is specified in the question or is clearly appropriate.

INFORMATION FOR CANDIDATES
This information is the same on the Printed Answer Book and the Question Paper.

- The number of marks is given in brackets **[ ]** at the end of each question or part question on the Question Paper.
- **You are reminded of the need for clear presentation in your answers.**
- The total number of marks for this paper is **72**.
- The Printed Answer Book consists of **12** pages. The Question Paper consists of **4** pages. Any blank pages are indicated.

INSTRUCTION TO EXAMS OFFICER / INVIGILATOR

- Do not send this Question Paper for marking; it should be retained in the centre or destroyed.

No calculator can be used for this paper

© OCR 2010 [Y/102/2693]
OCR is an exempt Charity

1 **(i)** Evaluate 9^0. **[1]**

(ii) Express $9^{-\frac{1}{2}}$ as a fraction. **[2]**

2 **(i)** Sketch the curve $y = -\dfrac{1}{x^2}$. **[2]**

(ii) Sketch the curve $y = 3 - \dfrac{1}{x^2}$. **[2]**

(iii) The curve $y = -\dfrac{1}{x^2}$ is stretched parallel to the y-axis with scale factor 2. State the equation of the transformed curve. **[1]**

3 **(i)** Express $\dfrac{12}{3+\sqrt{5}}$ in the form $a - b\sqrt{5}$, where a and b are positive integers. **[3]**

(ii) Express $\sqrt{18} - \sqrt{2}$ in simplified surd form. **[2]**

4 **(i)** Expand $(x-2)^2(x+1)$, simplifying your answer. **[3]**

(ii) Sketch the curve $y = (x-2)^2(x+1)$, indicating the coordinates of all intercepts with the axes. **[3]**

5 Find the real roots of the equation $4x^4 + 3x^2 - 1 = 0$. **[5]**

6 Find the gradient of the curve $y = 2x + \dfrac{6}{\sqrt{x}}$ at the point where $x = 4$. **[5]**

7 Solve the simultaneous equations

$$x + 2y - 6 = 0, \qquad 2x^2 + y^2 = 57.$$ **[6]**

8 **(i)** Express $2x^2 + 5x$ in the form $2(x+p)^2 + q$. **[3]**

(ii) State the coordinates of the minimum point of the curve $y = 2x^2 + 5x$. **[2]**

(iii) State the equation of the normal to the curve at its minimum point. **[1]**

(iv) Solve the inequality $2x^2 + 5x > 0$. **[4]**

© OCR 2010

9 **(i)** The line joining the points A (4, 5) and B (p, q) has mid-point M (−1, 3). Find p and q. **[3]**

AB is the diameter of a circle.

(ii) Find the radius of the circle. **[2]**

(iii) Find the equation of the circle, giving your answer in the form $x^2 + y^2 + ax + by + c = 0$. **[3]**

(iv) Find an equation of the tangent to the circle at the point (4, 5). **[5]**

10 **(i)** Find the coordinates of the stationary points of the curve $y = 2x^3 + 5x^2 - 4x$. **[6]**

(ii) State the set of values for x for which $2x^3 + 5x^2 - 4x$ is a decreasing function. **[2]**

(iii) Show that the equation of the tangent to the curve at the point where $x = \frac{1}{2}$ is $10x - 4y - 7 = 0$. **[4]**

(iv) Hence, with the aid of a sketch, show that the equation $2x^3 + 5x^2 - 4x = \frac{5}{2}x - \frac{7}{4}$ has two distinct real roots. **[2]**

© OCR 2010

OCR
RECOGNISING ACHIEVEMENT

Copyright Information

OCR is committed to seeking permission to reproduce all third-party content that it uses in its assessment materials. OCR has attempted to identify and contact all copyright holders whose work is used in this paper. To avoid the issue of disclosure of answer-related information to candidates, all copyright acknowledgements are reproduced in the OCR Copyright Acknowledgements Booklet. This is produced for each series of examinations, is given to all schools that receive assessment material and is freely available to download from our public website (www.ocr.org.uk) after the live examination series.

If OCR has unwittingly failed to correctly acknowledge or clear any third-party content in this assessment material, OCR will be happy to correct its mistake at the earliest possible opportunity.

For queries or further information please contact the Copyright Team, First Floor, 9 Hills Road, Cambridge CB2 1GE.

OCR is part of the Cambridge Assessment Group; Cambridge Assessment is the brand name of University of Cambridge Local Examinations Syndicate (UCLES), which is itself a department of the University of Cambridge.

© OCR 2010

OCR
RECOGNISING ACHIEVEMENT

ADVANCED SUBSIDIARY GCE

MATHEMATICS 4721

Core Mathematics 1

PRINTED ANSWER BOOK

Candidates answer on this Printed Answer Book

OCR Supplied Materials:
- Question Paper 4721 (inserted)
- List of Formulae (MF1)

Other Materials Required:
None

Monday 24 May 2010
Afternoon

Duration: 1 hour 30 minutes

Candidate Forename		Candidate Surname	

Centre Number						Candidate Number				

INSTRUCTIONS TO CANDIDATES
These instructions are the same on the Printed Answer Book and the Question Paper.

- Write your name clearly in capital letters, your Centre Number and Candidate Number in the spaces provided on the Printed Answer Book.
- **The questions are on the inserted Question Paper.**
- **Write your answer to each question in the space provided in the Printed Answer Book.** Additional paper may be used if necessary but you must clearly show your Candidate Number, Centre Number and question number(s).
- Use black ink. Pencil may be used for graphs and diagrams only.
- Read each question carefully and make sure that you know what you have to do before starting your answer.
- Answer **all** the questions.
- Do **not** write in the bar codes.
- You are **not** permitted to use a calculator in this paper.
- Give non-exact numerical answers correct to 3 significant figures unless a different degree of accuracy is specified in the question or is clearly appropriate.

INFORMATION FOR CANDIDATES
This information is the same on the Printed Answer Book and the Question Paper.

- The number of marks is given in brackets **[ ]** at the end of each question or part question on the Question Paper.
- **You are reminded of the need for clear presentation in your answers.**
- The total number of marks for this paper is **72**.
- The Printed Answer Book consists of **12** pages. The Question Paper consists of **4** pages. Any blank pages are indicated.

No calculator can be used for this paper

© OCR 2010 [Y/102/2693]
OCR is an exempt Charity

1 (i)	
1 (ii)	
2 (i)	
2 (ii)	

© OCR 2010

2 (iii)	
3 (i)	
3 (ii)	

© OCR 2010

4 (i)	
4 (ii)	

© OCR 2010

5	

6	

© OCR 2010

7	

© OCR 2010

8 (i)	
8 (ii)	
8 (iii)	
8 (iv)	

© OCR 2010

9 (i)	
9 (ii)	
9 (iii)	

© OCR 2010

9 (iv)	

© OCR 2010

10 (i)	

10 (iii)	

© OCR 2010

10 (iv)	

OCR
RECOGNISING ACHIEVEMENT

Copyright Information

OCR is committed to seeking permission to reproduce all third-party content that it uses in its assessment materials. OCR has attempted to identify and contact all copyright holders whose work is used in this paper. To avoid the issue of disclosure of answer-related information to candidates, all copyright acknowledgements are reproduced in the OCR Copyright Acknowledgements Booklet. This is produced for each series of examinations, is given to all schools that receive assessment material and is freely available to download from our public website (www.ocr.org.uk) after the live examination series.

If OCR has unwittingly failed to correctly acknowledge or clear any third-party content in this assessment material, OCR will be happy to correct its mistake at the earliest possible opportunity.

For queries or further information please contact the Copyright Team, First Floor, 9 Hills Road, Cambridge CB2 1GE.

OCR is part of the Cambridge Assessment Group; Cambridge Assessment is the brand name of University of Cambridge Local Examinations Syndicate (UCLES), which is itself a department of the University of Cambridge.

© OCR 2010